MESURES LECTURE DE L'HEURE

Prénom :

Date :

- Ecris l'heure du matin.

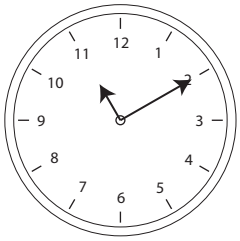

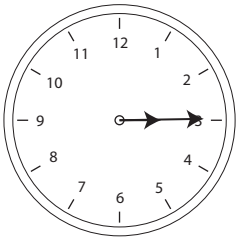

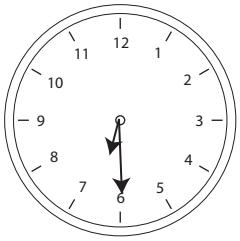

- Ecris l'heure de l'après-midi ou du soir.

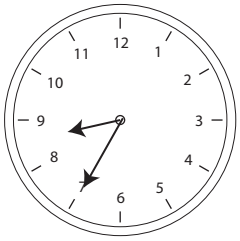

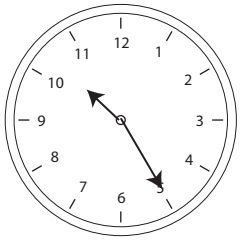

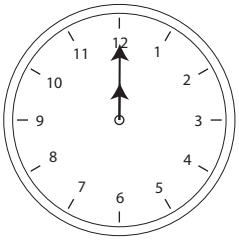

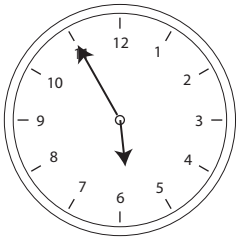

- Ecris l'heure de 3 manières différentes.

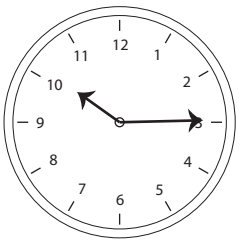

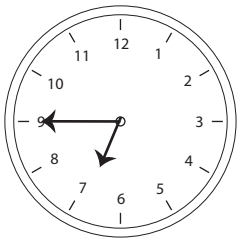

- Dessine les aiguilles.

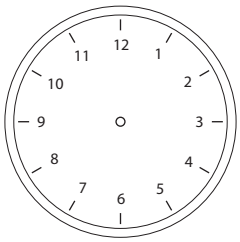

11h45

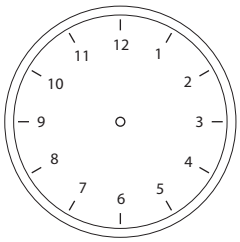

21h25

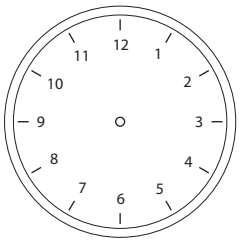

15h55

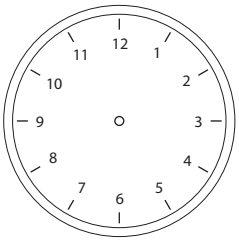

midi et demi

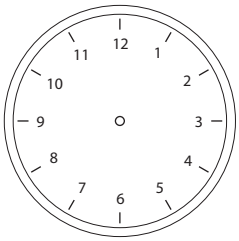

9 heures et quart

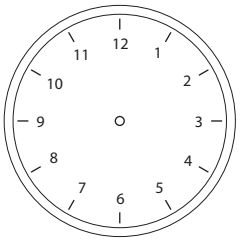

2 heures moins le quart

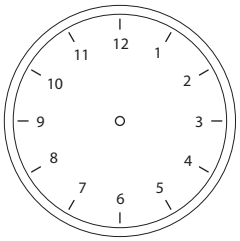

minuit moins vingt-cinq